CROSSRIVERRAIL

CONSTRUCTION ZONE

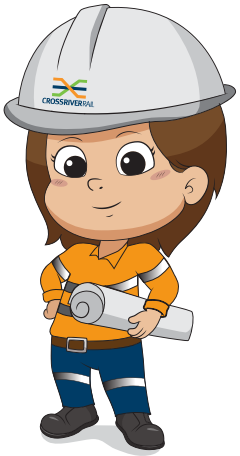

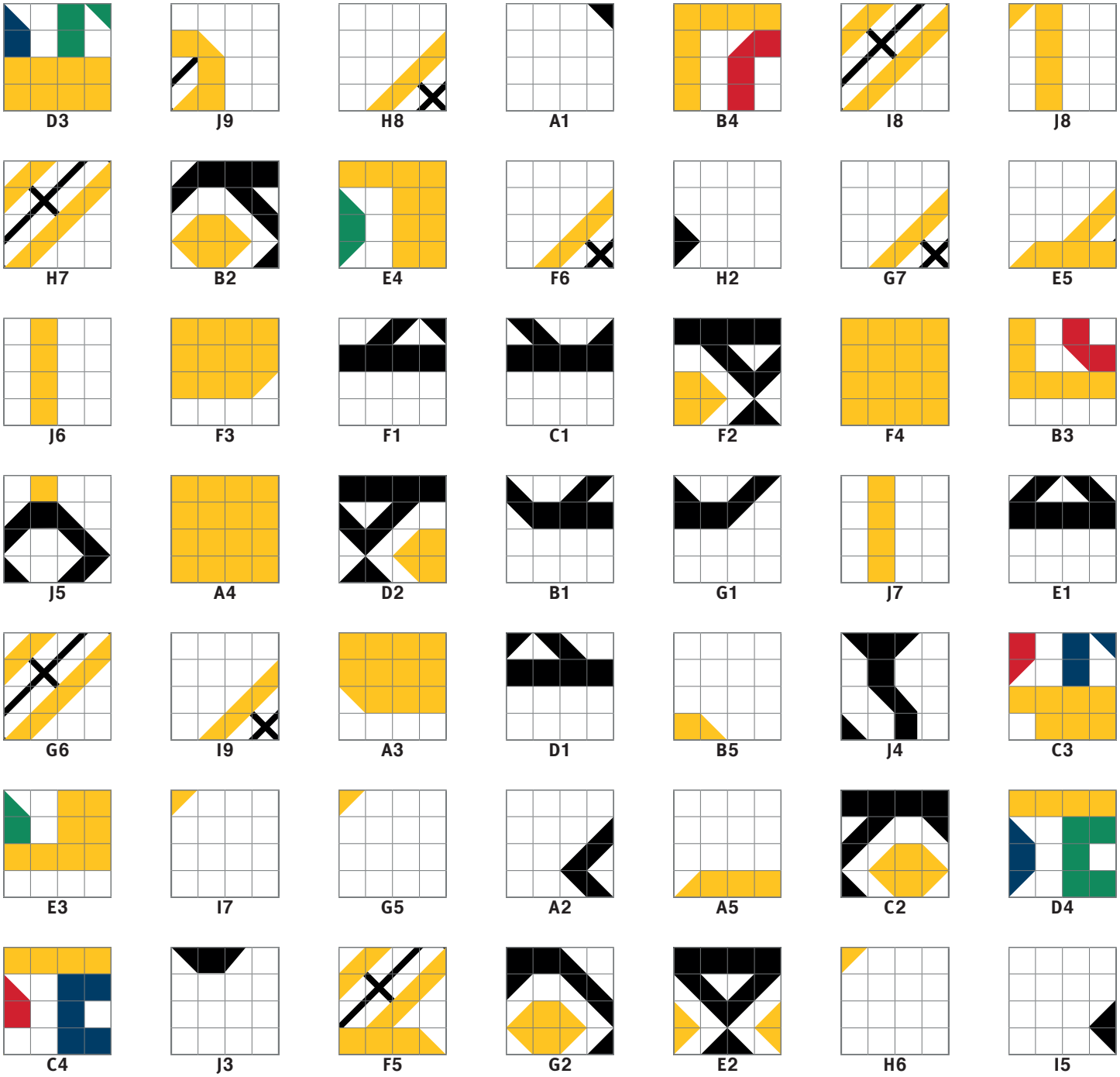

Reveal the hidden picture by copying the pieces (coordinates) into the correct locations on the grid.

The first one, D3 has been done for you.

CROSSRIVERRAIL EXPERIENCE CENTRE

IN PARTNERSHIP WITH QUEENSLAND MUSEUM

Queensland Government

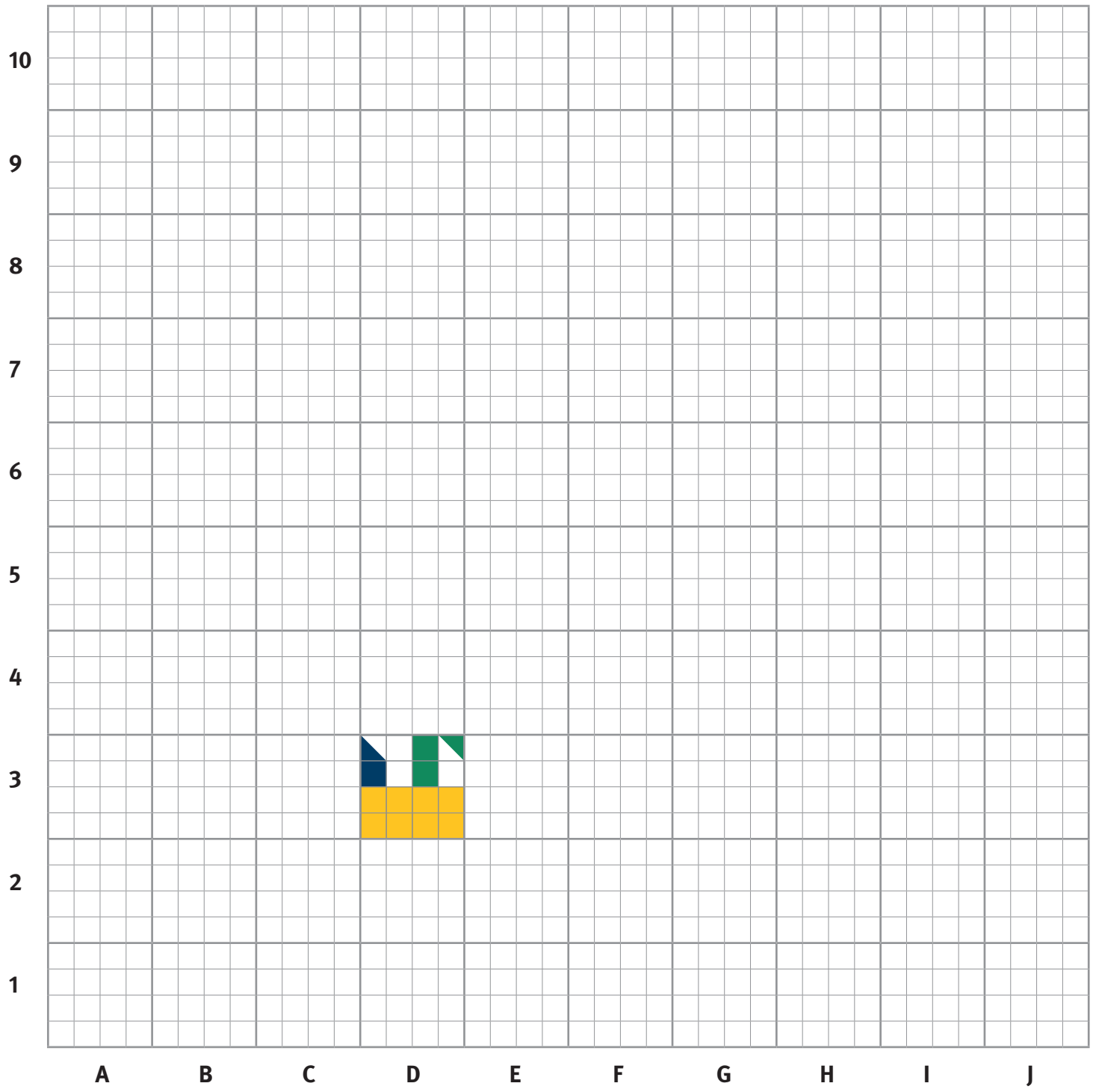

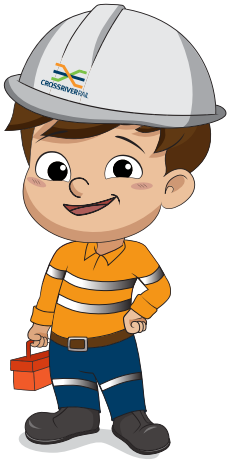

What type of machine can lift and lower materials and move them horizontally?

They have wire ropes and chains and are one of the tallest on the Cross River Rail worksites.

What am I? _____